Some CPSC 259 Sample Midterm and Final Exam Questions (Part 5)

These questions have appeared on previous exams. If you are studying for a midterm, please note that you are only responsible for material covered (so far) in class. Secondly, if you are studying for the final exam, and encounter a topic not covered in the current version of the course, you can safely ignore it. Ask on the course Discussion Board, if you're unsure.

1. {6 marks} (a) Write C statements (including any declarations) to dynamically allocate an array (using malloc) to hold exactly 300 auto records (structures) each having the following format:

```
struct auto {
int         autoID;
char *      name;
char *      description;
double      price;
};
```

(b) Write a FOR loop to initialize all the `autoIDs` in the array according to the following specification: The first element in the array has value 1, the 2nd has value 2, ..., the 300th element has value 3. (Don't write the whole program or the whole function.)

```
int  k;
```

2. {3 marks} Provide the most appropriate Big-O estimate for $T(n) = (n^2 + 30\, n \lg n)\,(6 + 3 \lg n)$. You *don't* need to show witnesses, and you *don't* need to formally prove your result, but you must justify your answer (e.g., a few words are OK).

3. {5 marks} What is the output from the following short program? (Write down any assumptions, if you need to make any.) Briefly, show your work.

```
#include <stdio.h>
#include <stdlib.h>

double calculations( int a, int * b, double * c);

int main(void)
{
   int     A = 20;
   int     B = 10;      /* assume B has address 200008 */
   double  C = 2.5;     /* assume C has address 200000 */
   double  D;

   D = calculations(A, &B, &C);
   printf("%d %d %.2f %.2f\n", A, B, C, D);
```

```
   system("pause");
   return 0;
}


double calculations( int num1, int * num2, double * num3 )
{
   num1  = (int) *num3;
   *num3 = 10 * *num2;

   return (*num3 * num1);
}
```

4.

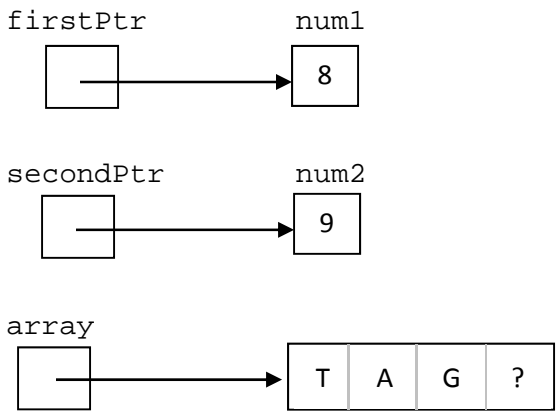

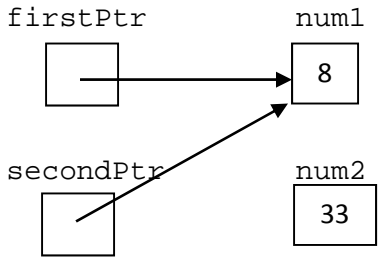

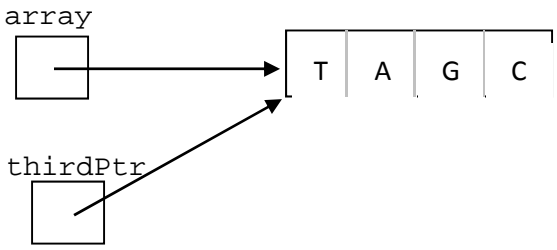

{5 marks} The following code creates structures represented by the diagrams below:

```
int num1 = 8;
int num2 = 9;
int *firstPtr = &num1;
int *secondPtr = &num2;
char array[4] = {'T', 'A', 'G', '?'};
```

Write the few lines of code necessary to change the above diagrams to the diagrams below, but <u>do not use the variable names `num1` and `num2` in your solution</u>. Carefully note that <u>two data values have been changed below</u> (to 33 and 'C')—in addition to the changes that you can see with respect to the pointers. Write your answer on the right hand side, or below.

array
T
A
G
C
thirdPtr